Module 4

Chemical Thermodynamics & Equlibrium

Session Slides with Notes

This PDF includes the teaching slides the Integrated MCAT Course (www.integrated-mcat.com). Many of the figures used in this presentation are creations of the Integrated MCAT Course, published under a Creative Commons Attribution NonCommercial ShareAlike License. Attribution information for the public license figures which are not our creations, as well as downloadable teaching slides, can be found at www.integrated-mcat.com/image_archive.php.

The entropy of the world
only increases.

It never decreases.

The greater the number of microstates corresponding to a given macrostate the greater the probability of the macrostate.

Chemical Thermodynamics

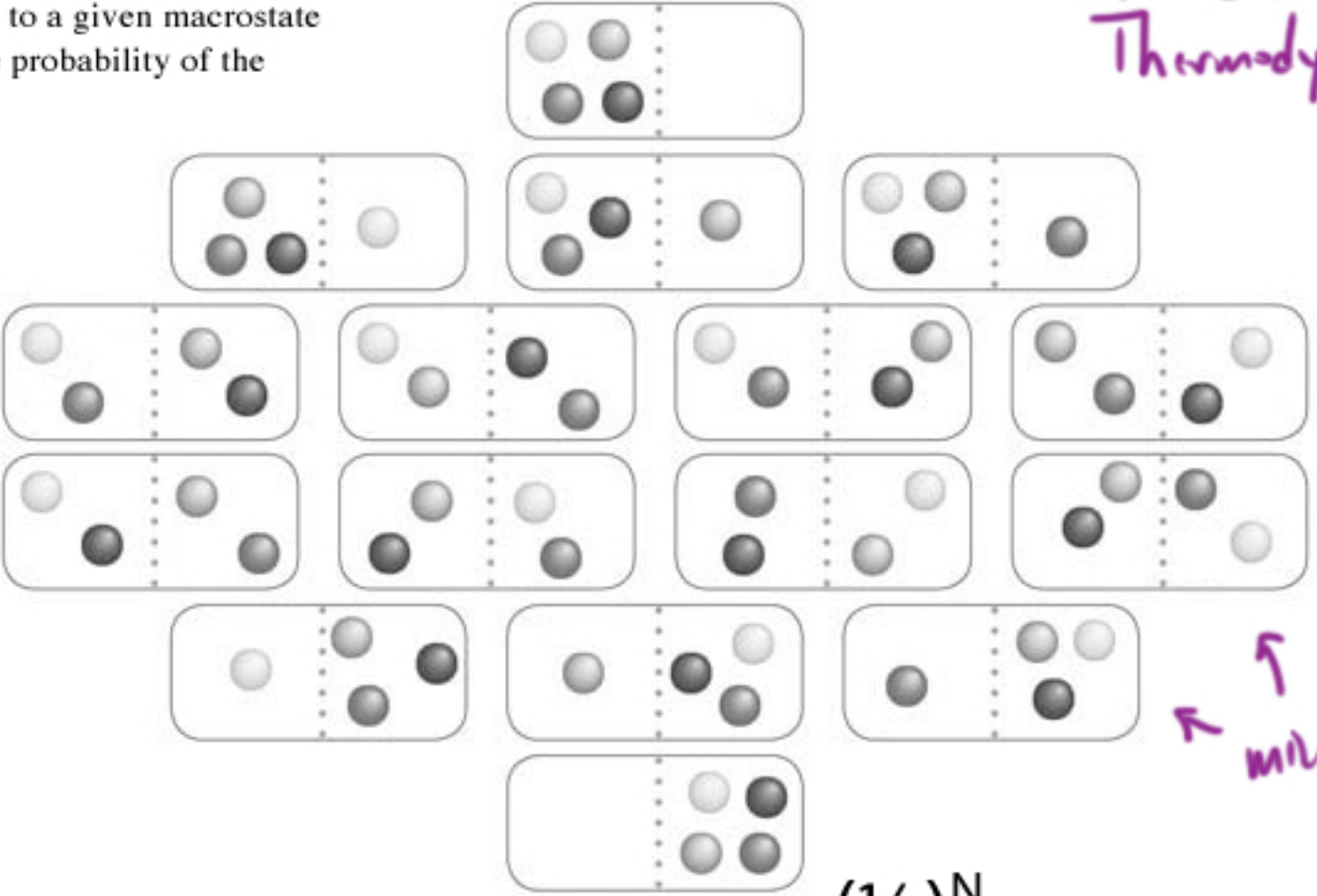

microstates

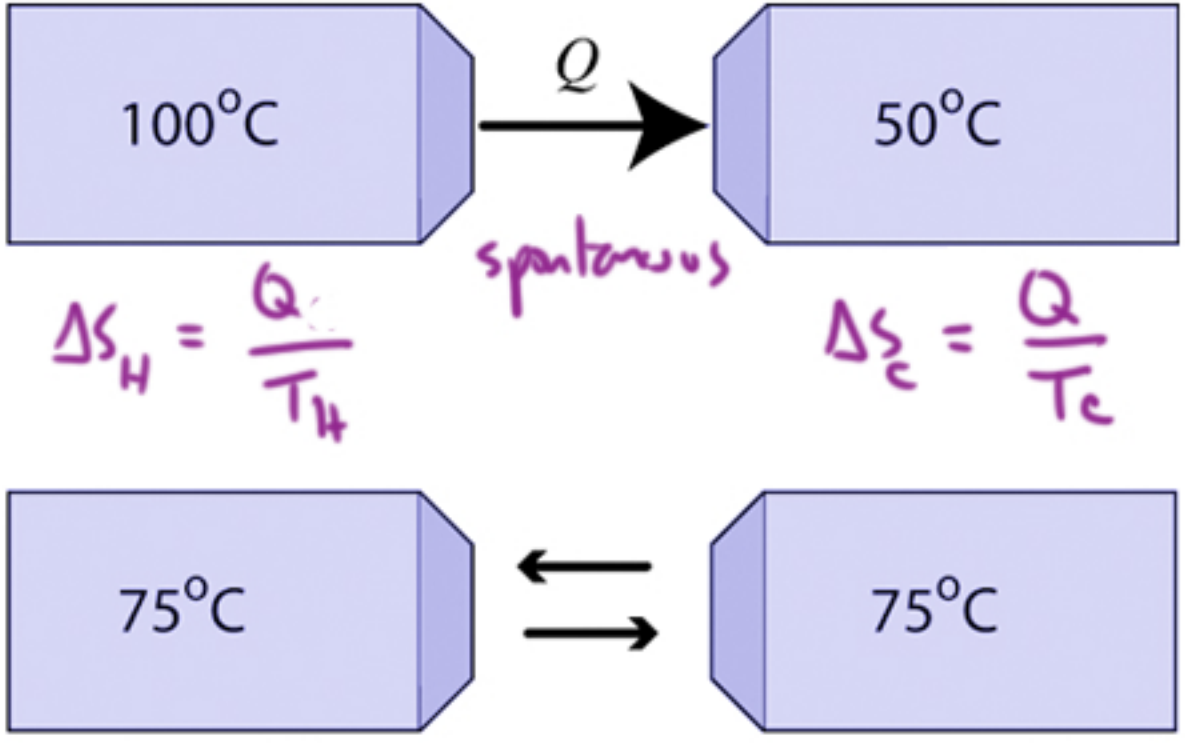

probability of all particles being in half the container $(1/2)^N$

(simplified)

$$\Delta S = \frac{Q}{T}$$

$$\Delta S_H = \frac{Q}{T_H}$$

$$\Delta S_c = \frac{Q}{T_c}$$

$$\Delta S_{universe} \oplus$$

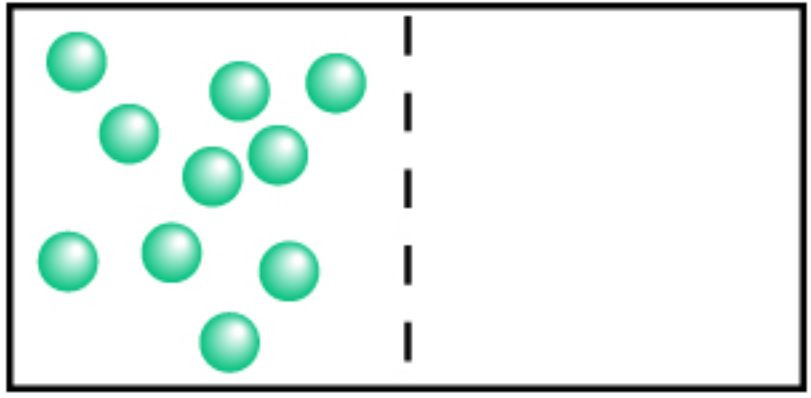

ΔS_{system} is $\oplus$

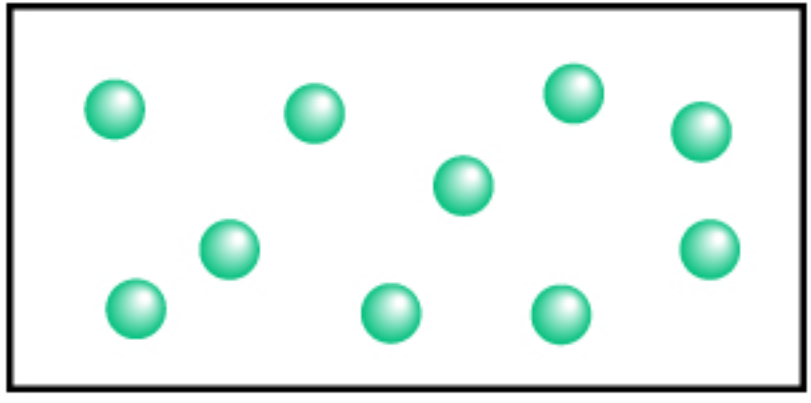

$\Delta S_{universe}$ is also $\oplus$

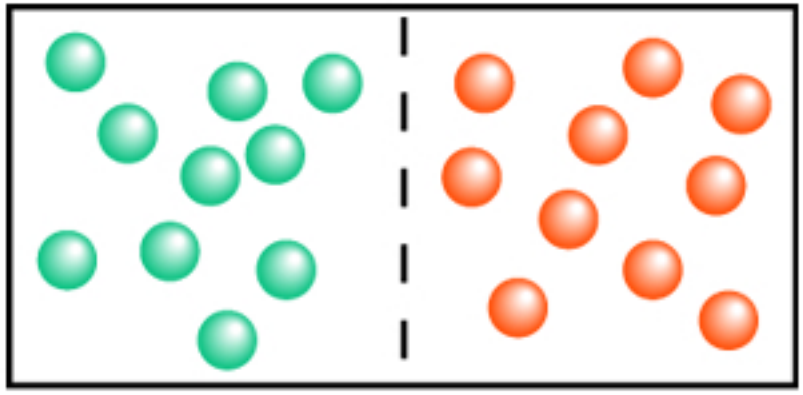

entropy of mixture

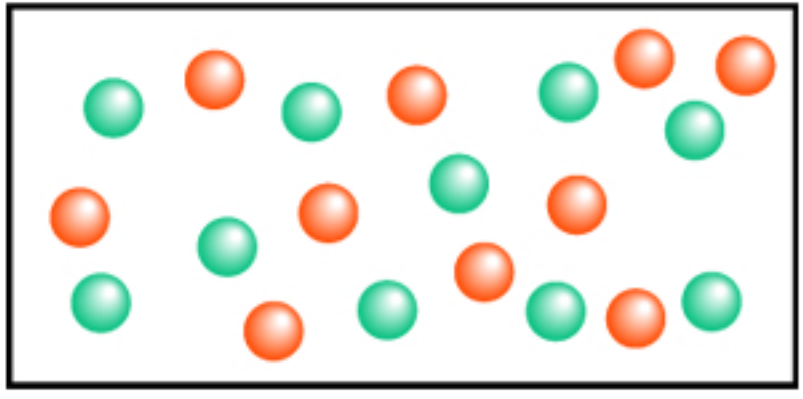

ΔS_{system} ⊕

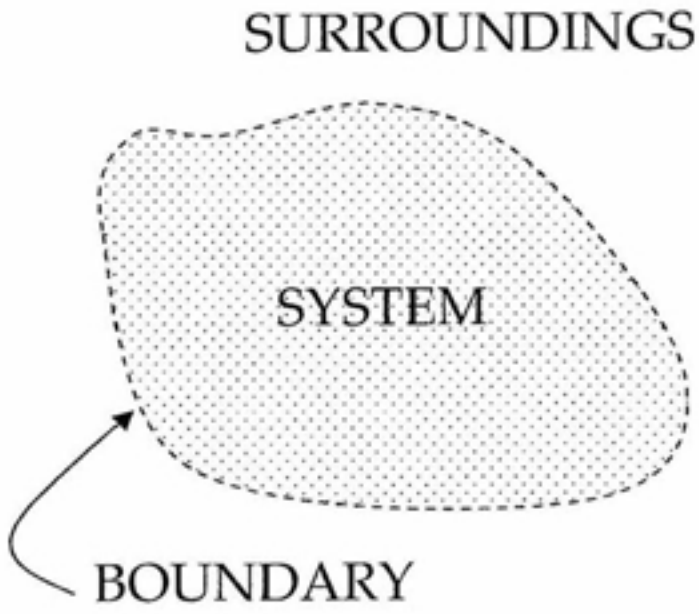

$$\Delta S_{\text{world}} = \Delta S_{\text{system}} + \Delta S_{\text{environment}}$$

$$\Delta S_{\text{environment}} = \frac{Q_{\text{environment}}}{T}$$

$\Delta S_{\text{surroundings}}$ is because of heat flow

Universe = system + surroundings

$$G = H - TS$$

entropy of the system

A state function that when it changes means the entropy of the universe changed.

$$\Delta G = \Delta H - T\Delta S$$

$$\frac{-\Delta G}{T} = \frac{-\Delta H}{T} + \Delta S$$

$\Delta S_{universe}$

$\Delta S_{surroundings}$

ΔS_{system}

when $\Delta G = 0$

$$\frac{\Delta H}{T} = \Delta S_{system}$$

1

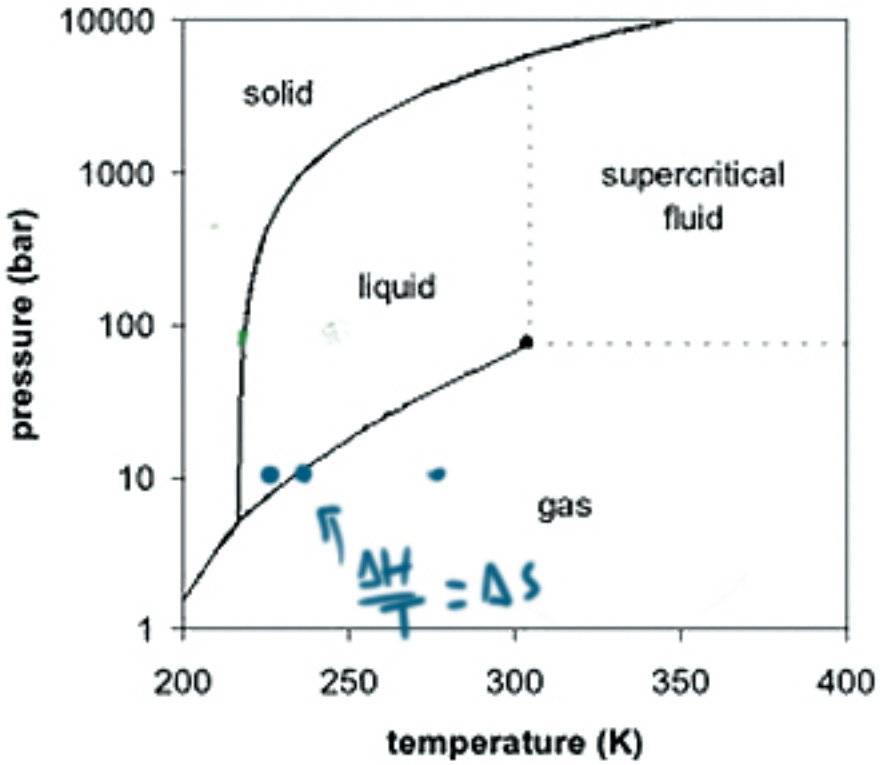

10 bar 225 K

gas → liquid

$G_{gas} > G_{liquid}$

10 bar 275 K

liquid → gas

$G_{liquid} > G_{gas}$

$$-\frac{\Delta G}{T} = -\frac{\Delta H}{T} + \Delta S_{system}$$

favors liquid

favors gas

! $Q = \frac{[NH_3]^2}{[H_2]^3[N_2]}$

standard free energy change

ΔG^o describes $[A] = [B]$

1M

$$3\,H_2\,(g) + N_2\,(g) \longrightarrow 2\,NH_3\,(g) \qquad \Delta G^o = -16.4 \text{ kJ at } 298K$$

with all $[NH_3]$ and no $[H_2][N]$

$$\Delta G = \Delta G^o + RT \ln Q$$

$\Delta G = \Delta G^o + 2.3RT \log Q$

$Q \to K$ as $\Delta G \to 0$

$$\Delta G^o = -RT \ln K_{eq}$$

$\Delta G^o = -2.3RT \log K$

$[A] \rightleftharpoons [B]$

$Q = \frac{[B]}{[A]}$

$$K_{eq} = e^{\left(\frac{-\Delta G^o}{RT}\right)}$$

$K = e^{-\Delta G^o/RT}$

If ΔG^o is ⊖

K is a big #

If ΔG^o is ⊕

K is a tiny #

Which of the following statements about the relationship between ΔG^0, the standard free energy change, and K, the thermodynamic equilibrium constant, is untrue?

A. If ΔG_0 is large and positive, K is very small.
B. If ΔG_0 is large and negative, K is very large.
C. If ΔG_0 is zero, $K = 1$.
D. All of the above are true.

Which of the following is the proper expression of K_c for the following reaction?

$$4NH_3\,(g) + 5O_2\,(g) \rightleftharpoons 4NO\,(g) + 6H_20\,(g)$$

A. $\dfrac{[NH_3]\,[O_2]}{[NO]\,[H_2O]}$

B. $\dfrac{4[NO]\,6[H_2O]}{4[NH_3]\,5[O_2]}$

C. $\dfrac{[NO]^4\,[H_2O]^6}{[NH_3]^4\,[O_2]^5}$

D. $\dfrac{[NH_3]^4\,[O_2]^5}{[NO]^4\,[H_2O]^6}$

The equilibrium constant under standard conditions for the reaction of SO_2 with O_2 to form SO_3, $K_c = 1.5 \times 10^{-1}$

$$2SO_2\,(g) + O_2\,(g) \rightleftharpoons 2SO_3\,(g)$$

If 0.01 mol of each of the three gases are present along with argon in a 1 liter container at STP, which of the following is occuring?

A. The forward reaction occurs at a higher rate than the reverse reaction.

B. The reverse reaction occurs at a higher rate than the forward reaction.

C. The reaction is at equilibrium.

D. Pressure is increasing in the container.

$$Q = \frac{[SO_3]^2}{[SO_2]^2[O_2]}$$

$$= \frac{(.01)^2}{(.01)^2(.01)}$$

$$Q = 100$$

Glutamate Dehydrogenase

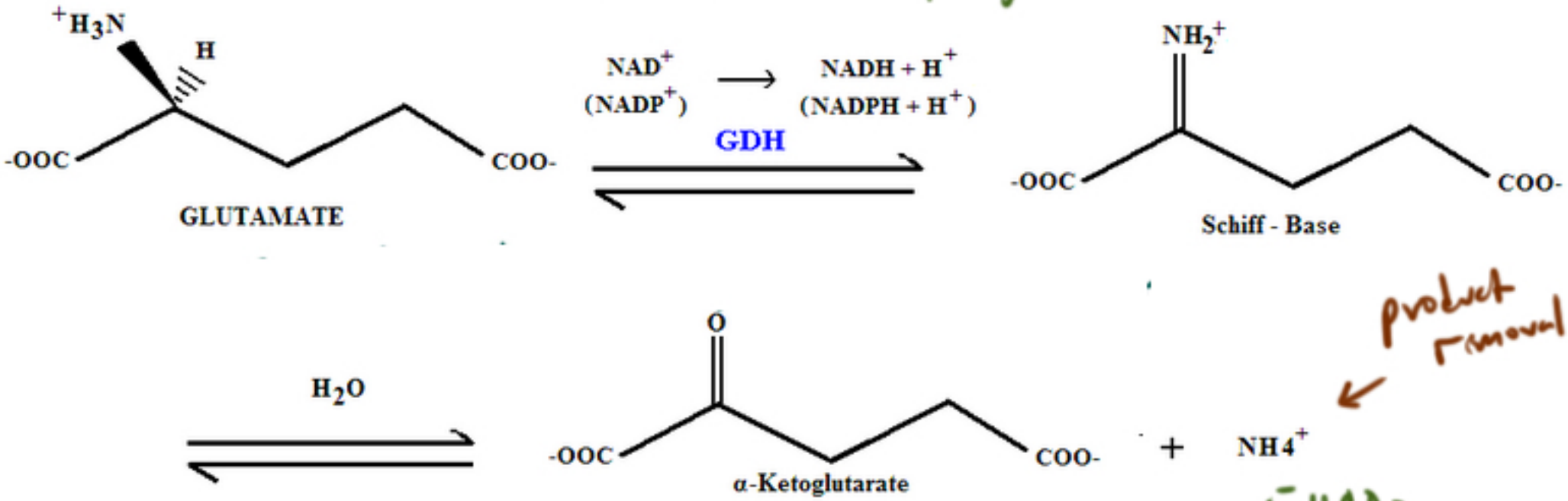

product removal

HCO_3^- + 2ATP

carbamoyl phosphate

ornithine

citrulline

urea cycle

ΔG° is somewhat ⊕

However $[NH_4^+]$ is kept very low.

$$\overset{\ominus}{\Delta G} = \overset{\oplus}{\Delta G^\circ} + RT \overset{\ominus}{\ln Q}$$

Glycogen Phosphorylase

storage of glucose

product removal

$$\text{glycogen}_{(n\ \text{residues})} + P_i \rightleftharpoons \text{glycogen}_{(n-1\ \text{residues})} + \text{glucose-1-phosphate}$$

in liver and muscle

phosphoglucomutase

glucose-6-phosphate

glucose-6 phosphatase

glucose

ΔG° is actually $\oplus$

However in physiology $\frac{[G1P]}{[P_i]} \sim \frac{1}{1000}$

$$\overset{\ominus}{\Delta G} = \overset{\oplus}{\Delta G^\circ} + RT \overset{\ominus}{\ln Q}$$

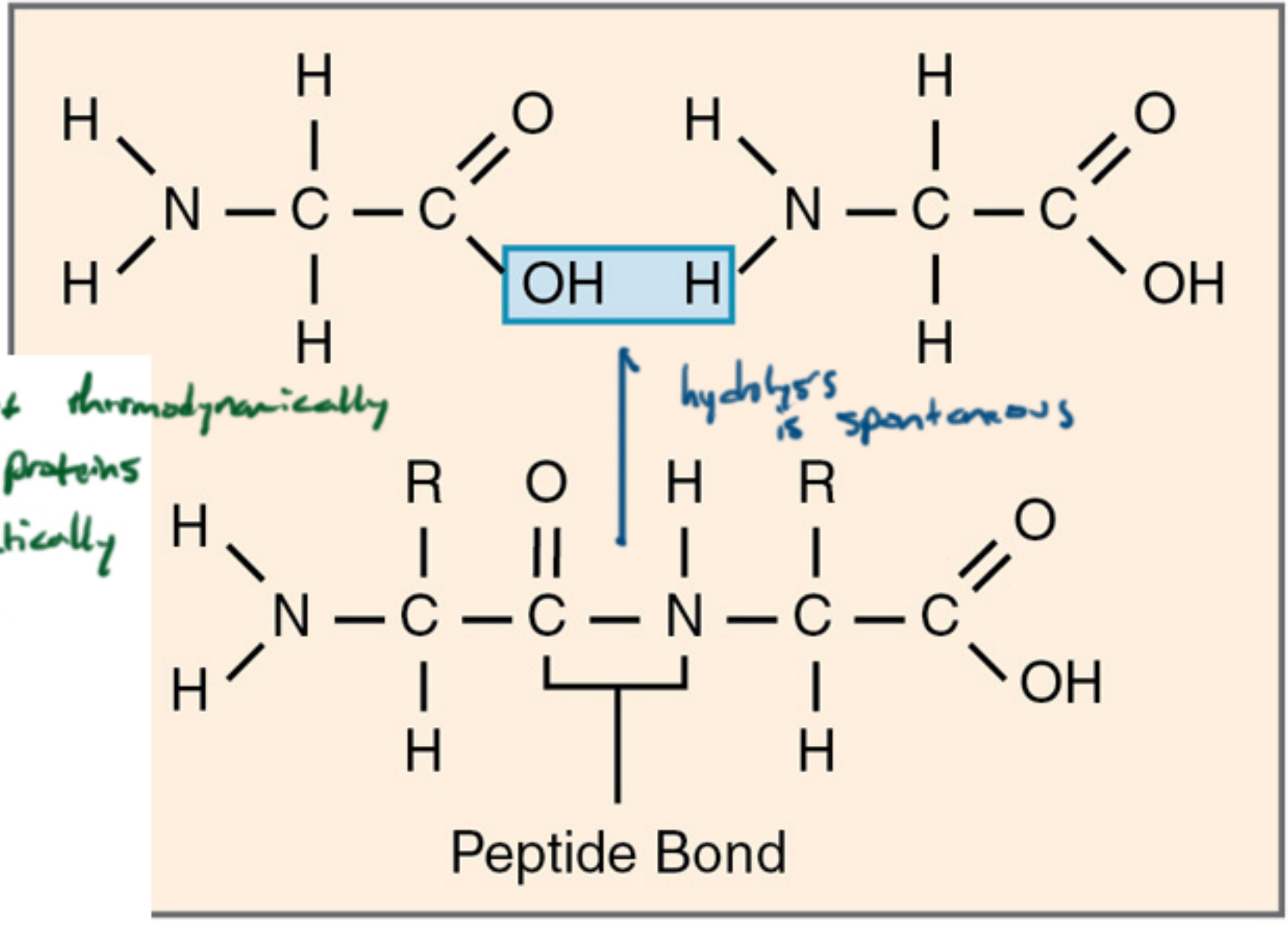

While not thermodynamically stable, proteins are kinetically stable.

Hydrolysis of ATP

$\Delta G^\circ \sim -30\ kJ$

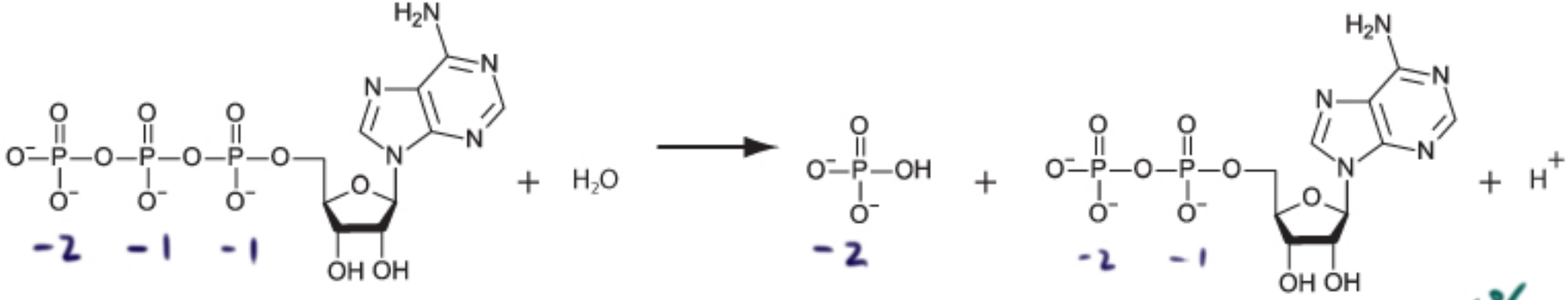

$U_e = \frac{kq_1q_2}{r}$

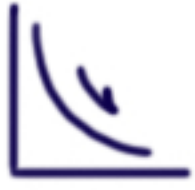

ΔU is ⊖

ΔH is ⊖

ΔG is ⊖

$K = e^{-\Delta G^\circ/RT}$

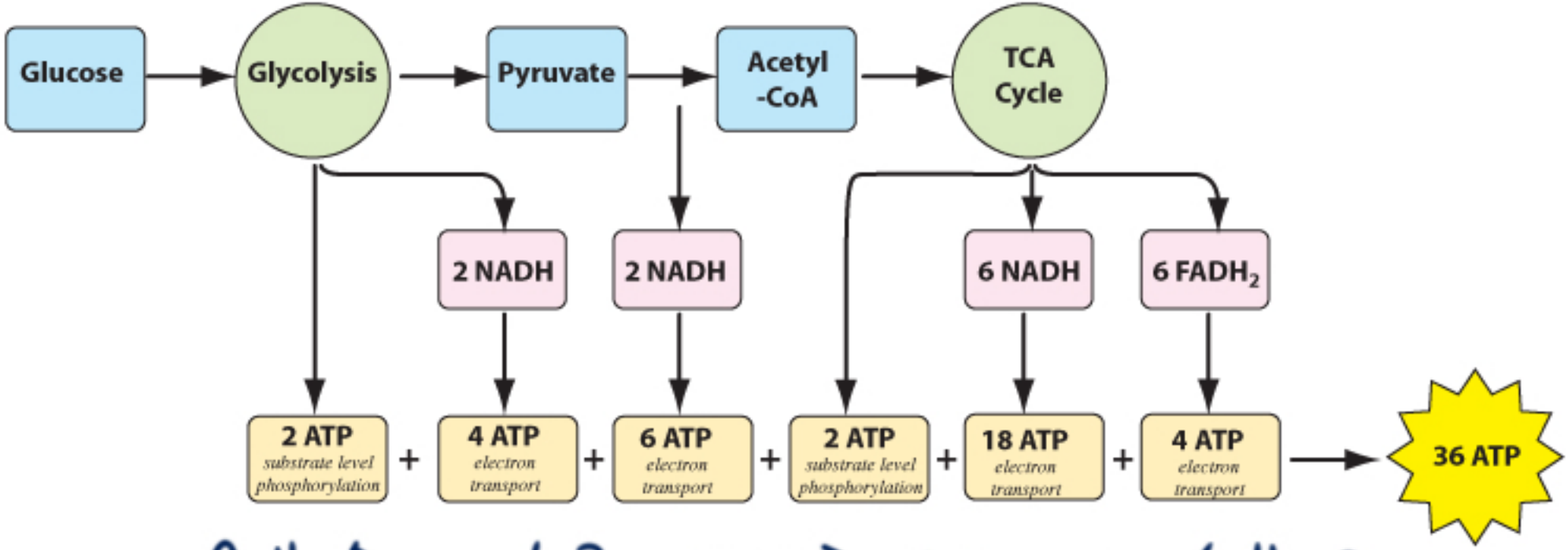

with ATP

$K = e^{(-\Delta G^\circ_A + \Delta G^\circ)/RT}$

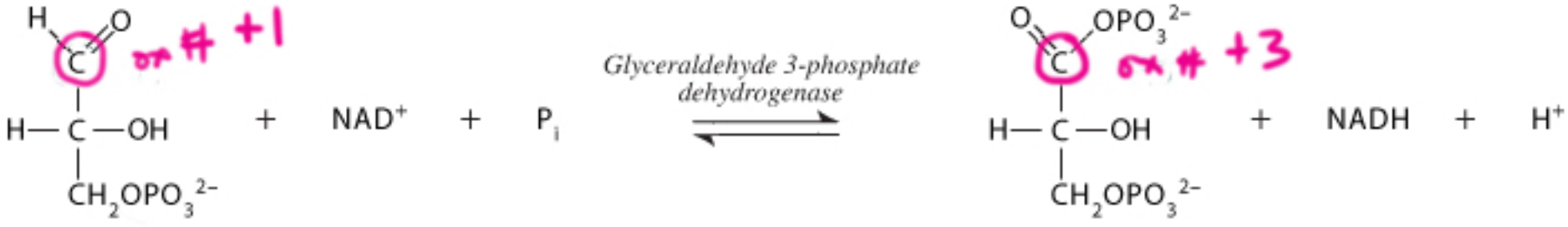

$$C_6H_{12}O_6 + 6O_2 \longrightarrow 6CO_2 + 6H_2O$$

$$\Delta G^\circ \sim -3000\ kJ$$

$$36\ ADP + 36\ P_i \longrightarrow 36\ ATP \qquad \Delta G^\circ \sim 1100\ kJ$$

G3P

1,3 BPG

$\Delta G \sim 0$

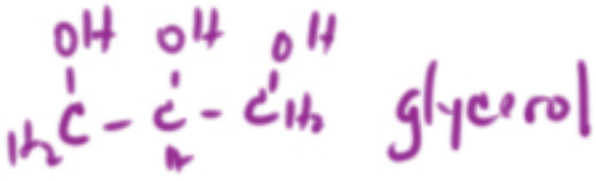

glycerol

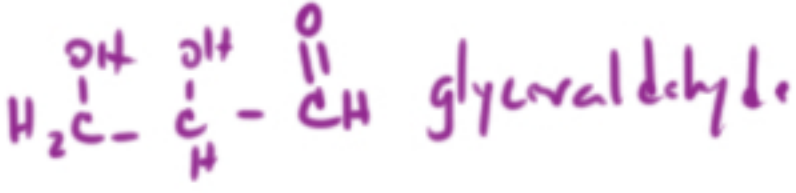

glyceraldehyde

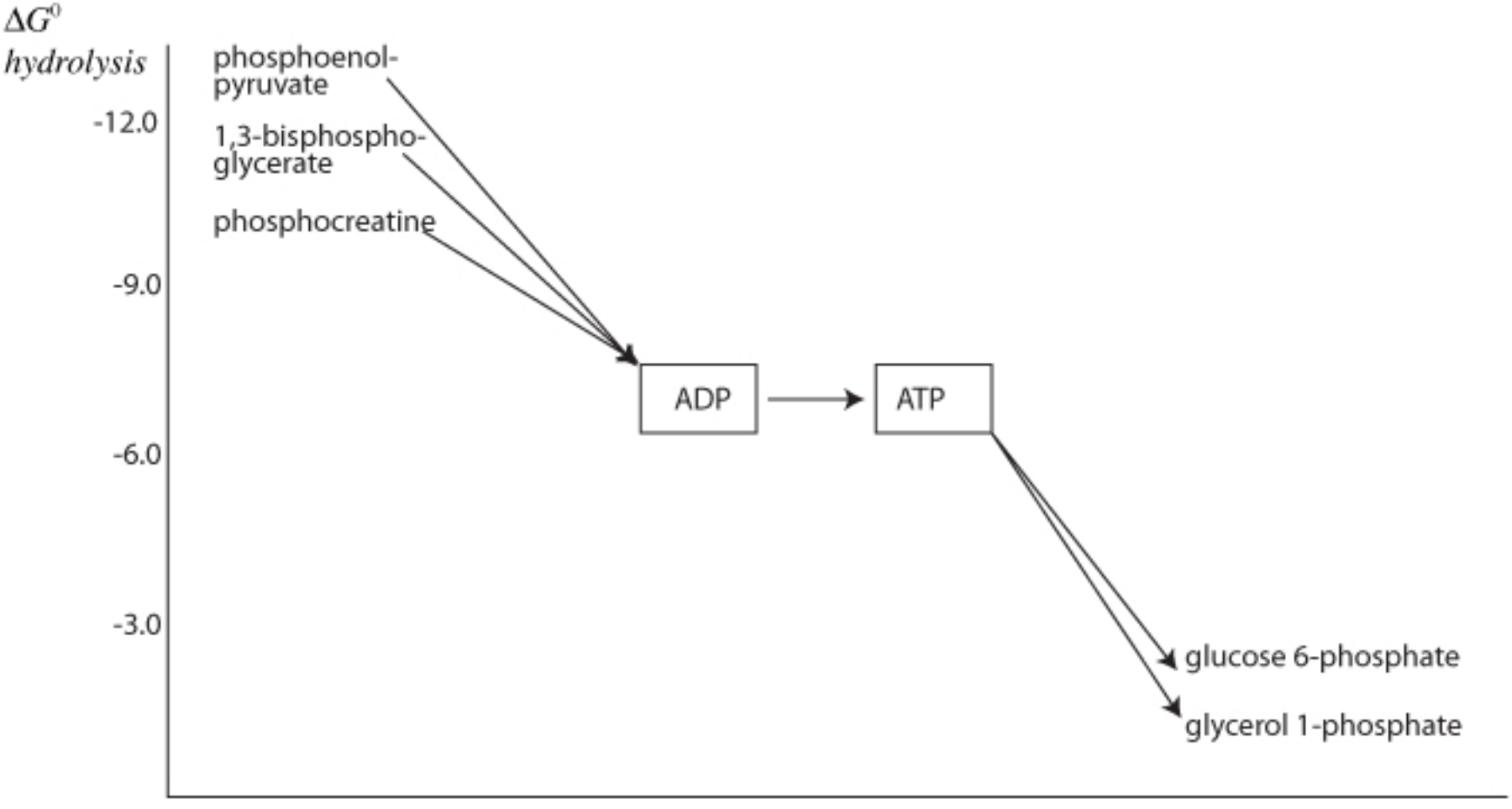
ΔG^0
hydrolysis
-12.0
-9.0
-6.0
-3.0
phosphoenol-
pyruvate
1,3-bisphospho-
glycerate
phosphocreatine
ADP
ATP
glucose 6-phosphate
glycerol 1-phosphate

$$3\,H_2\,(g) + N_2\,(g) \longrightarrow 2\,NH_3\,(g)$$

$\Delta H^o = -46.2$ kJ mol^{-1}

$\Delta S^o = -389$ J K^{-1} mol^{-1}

$\Delta G^o = -16.4$ kJ at 298K

exothermic reaction

increasing T favors endothermic direction

if endothermic this would be ⊕

if $T_2 > T_1$

$$\ln \frac{K_1}{K_2} = \left(-\frac{\Delta H^o}{R}\right)\left(\frac{1}{T_1} - \frac{1}{T_2}\right)$$

then this will be ⊕

then $K_1 > K_2$ reaction shifted to favor reagents

$$O_2 \rightleftharpoons 2\,O \qquad \textit{low temperature}$$

$$O_2 \rightleftharpoons 2\,O \qquad \textit{very high temperature}$$

Le Chatelier

If a chemical system at equilibrium experiences a change in concentration, temperature, volume, or partial pressure, then the equilibrium shifts to counter-act the imposed change.

- Concentration - adding reagent or removing product drives a reaction forward

- Temperature - Increasing T favors the endothermic direction.

$$\text{heat} + A \rightleftharpoons B$$

- Pressure - Increasing P favors the smaller volume (fewer moles of gas)

The reaction of sulfur dioxide with oxygen is as follows:

$$3SO_2\,(g) + O_2\,(g) \rightleftharpoons 2SO_3\,(g) \quad + \text{heat}$$

$\Delta H = -197.8$ KJ mol-1

At 1000°C and 0.3 atm, the equilibrium constant, K_p, is equal to 3.42. Which of the following strategies would increase the yield of sulfur trioxide?

equilibrium

I. Increasing the pressure of the reaction vessel
~~II.~~ Introducing a catalyst
~~III.~~ Heating the reaction vessel further

A. I
B. I and III
C. II and III
D. I, II and III

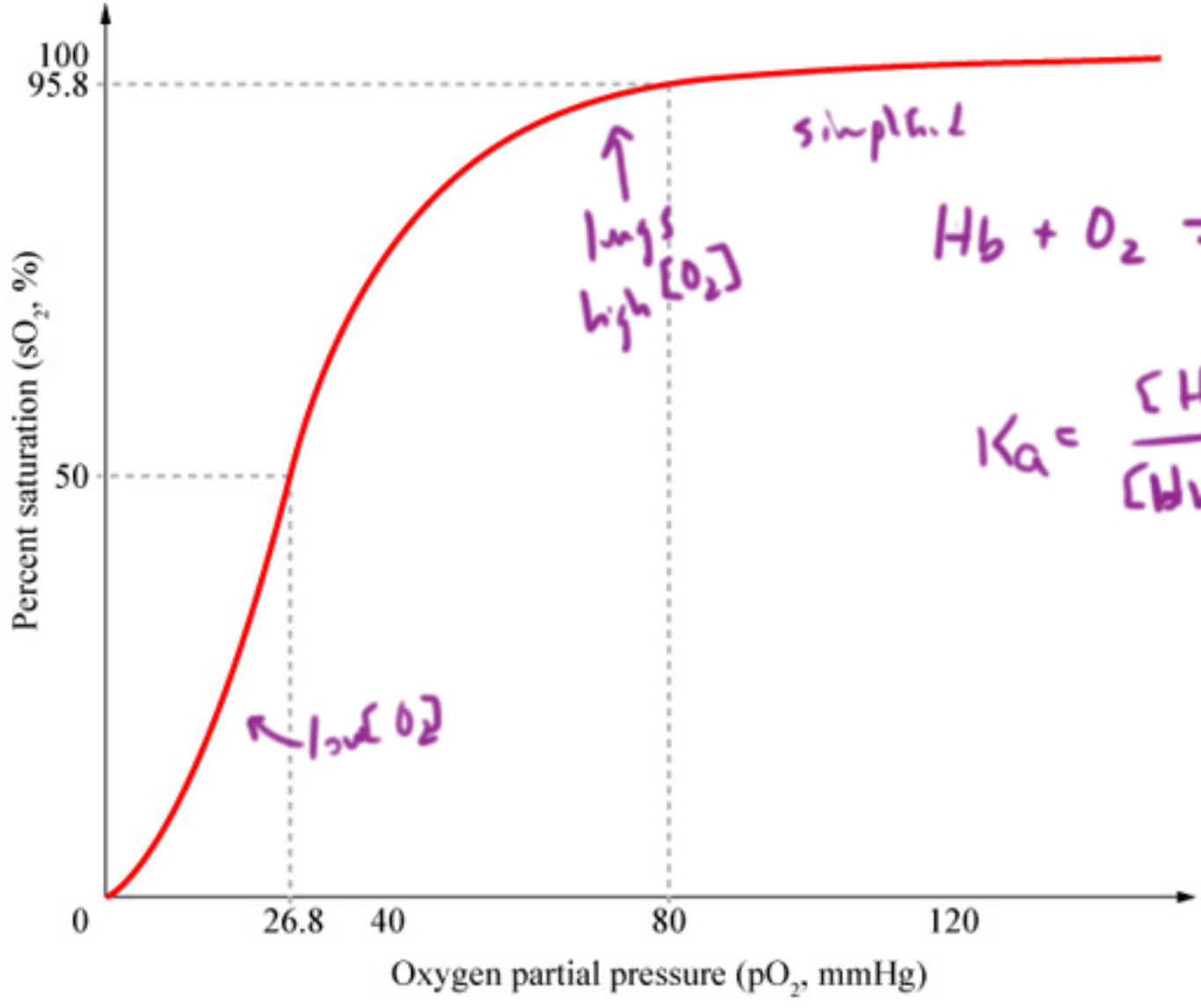

$$Hb + O_2 \rightleftharpoons HbO_2$$

$$K_a = \frac{[HbO_2]}{[Hb][O_2]}$$